Name _____ Date _____

Graphing

Slope-Intercept Form

Solve for *y*, state the *m* and *b*, and graph.

1.

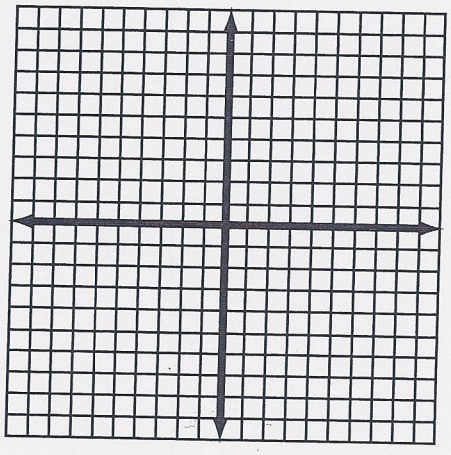

$2x + 3y = 9$

2.

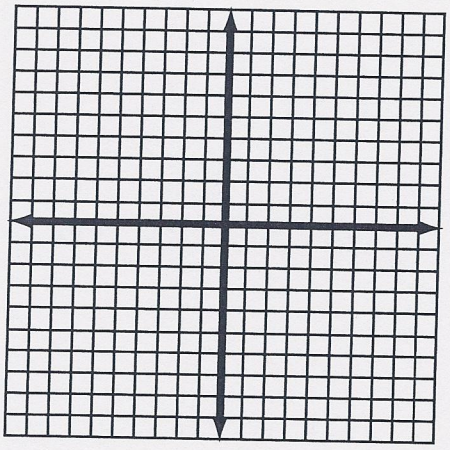

$x - 3y + 9 = 0$

3.

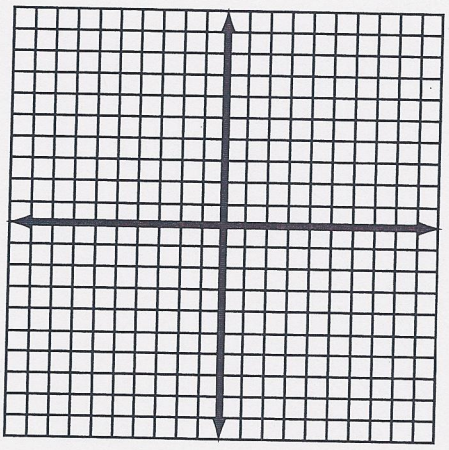

$6x + 2y = 12$

4.

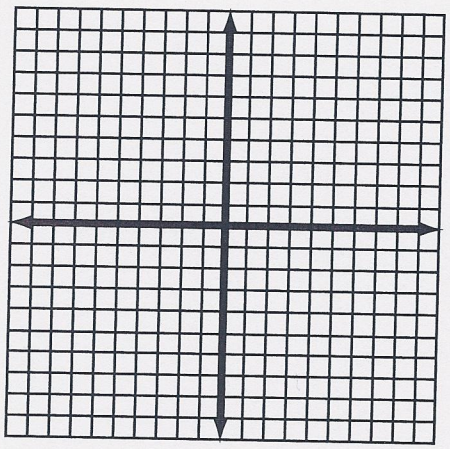

$y = 2x - 4$

5.

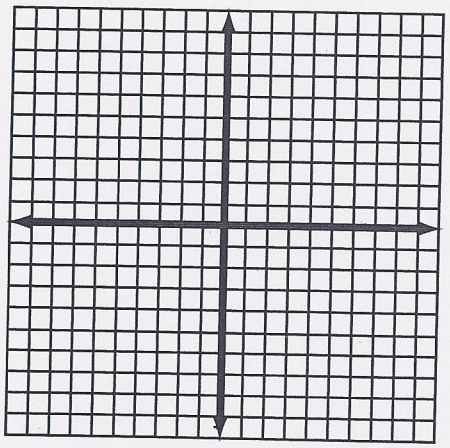

$5x - y = 7$

6.

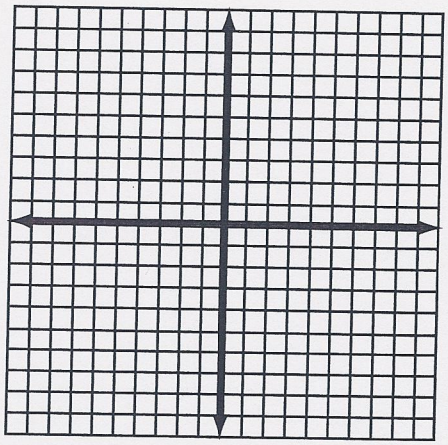

$x - 3y + 6 = 0$

CD-104316 • © Carson-Dellosa