Name _____ Date _____

Graphing

Slope-Intercept Form

Solve for *y*, state the *m* and *b*, and graph.

1.

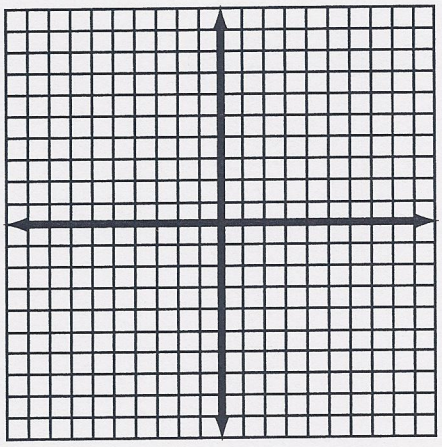

$6x - 4y + 8 = 0$

2.

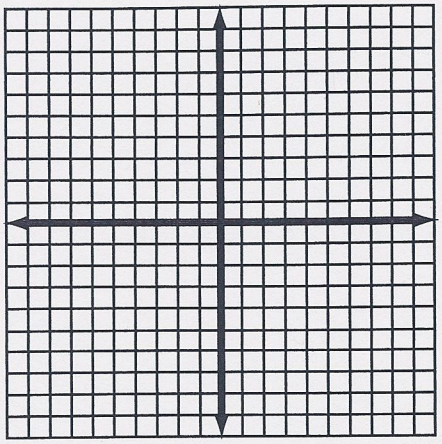

$y = 4x - 2$

3.

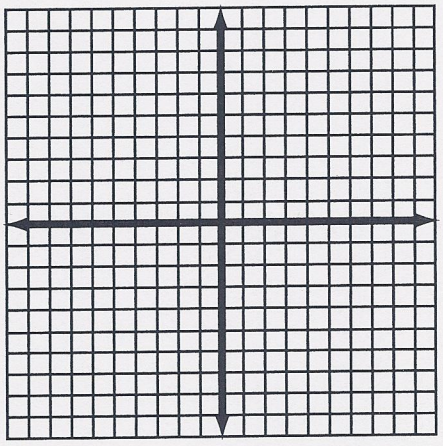

$5x + 3y = 18$

4.

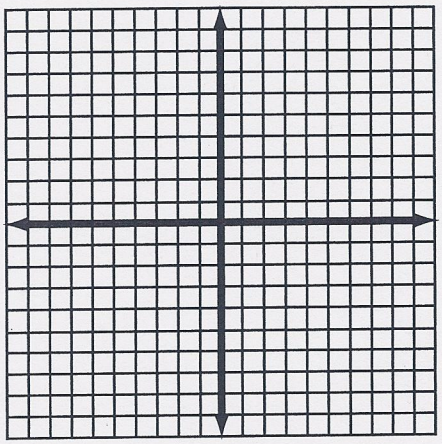

$2y = 4x - 16$

5.

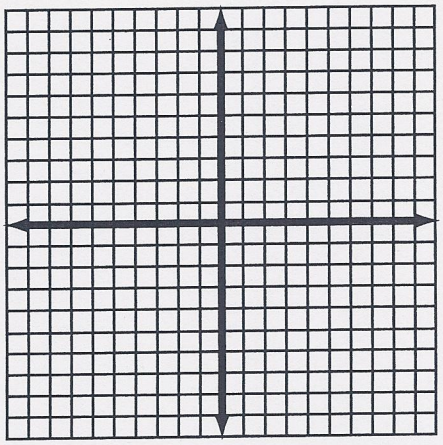

$3x - 3y = 12$

6.

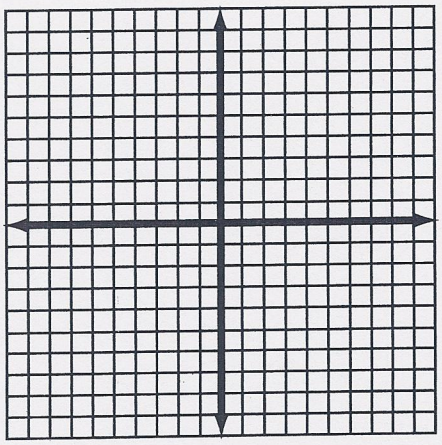

$y = 2x + 1$